Name: Date:

Teacher: Class:

Perimeter and Area

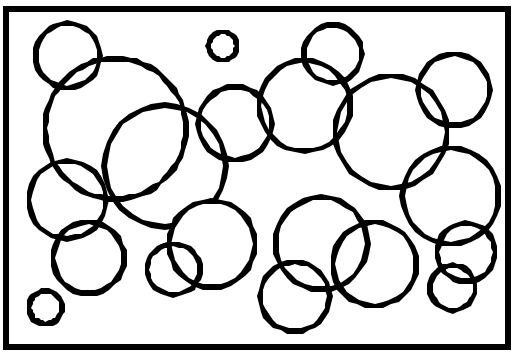

Find the perimeter.

1. _____

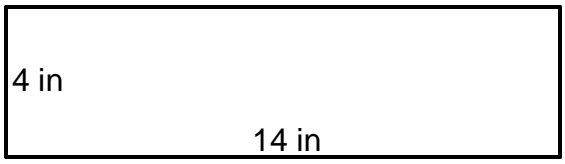

2. _____

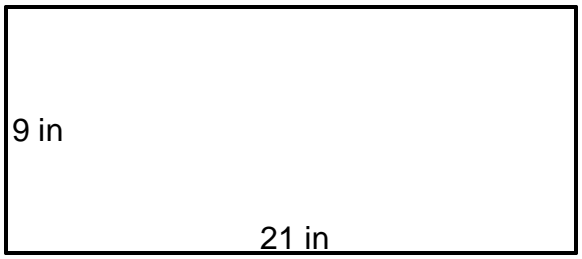

3. _____

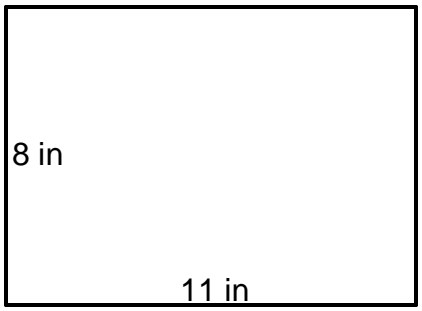

4. _____

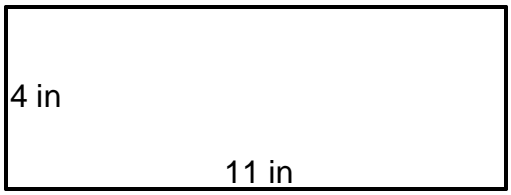

5. _____

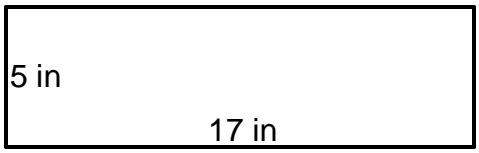

6. _____

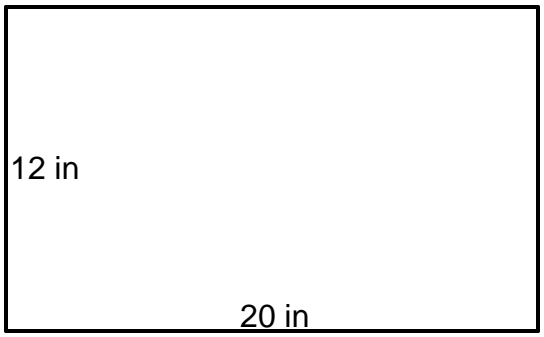

©Cybersleuthkids http://cybersleuth-kids.comWS#: **Score:**

Answer Key Date:

Teacher: Class:

Perimeter and Area

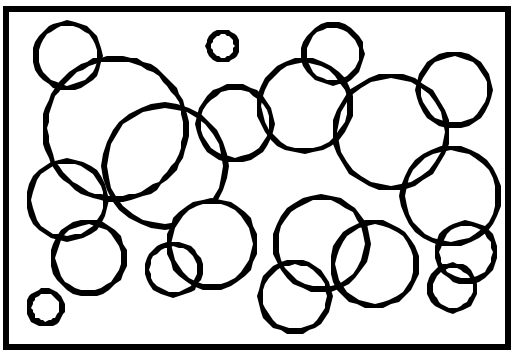

Find the perimeter.

1.

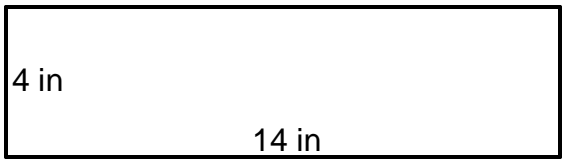

P=36in

2.

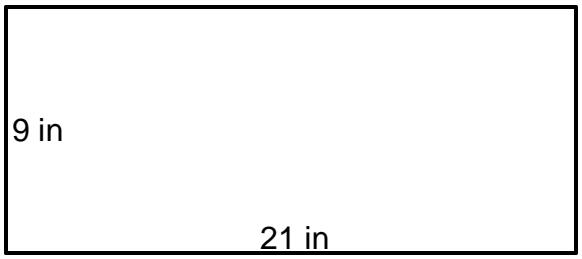

P=60in

3.

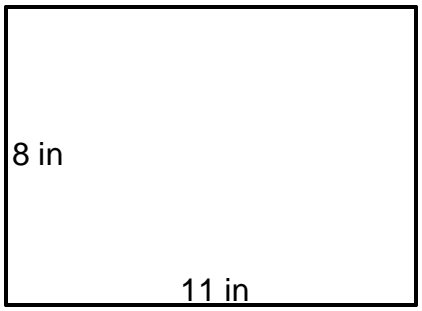

P=38in

4.

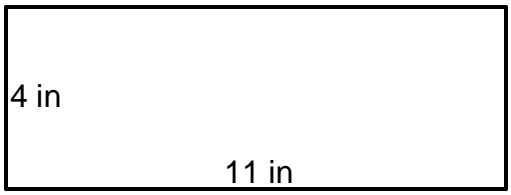

P=30in

5.

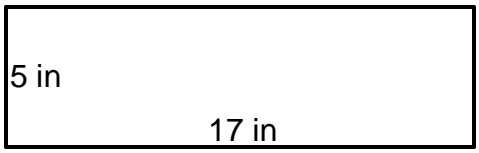

P=44in

6.

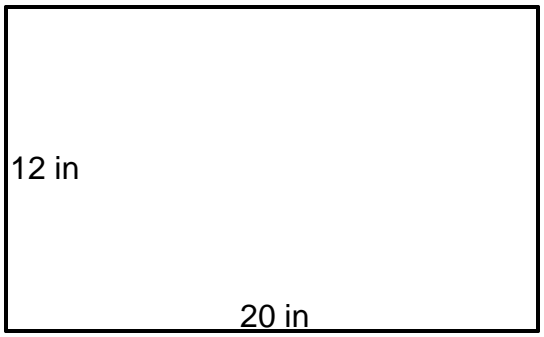

P=64in

©Cybersleuthkids http://cybersleuth-kids.comWS#: **Score:**