Name: Date:

Class: Teacher:

Time Challenge

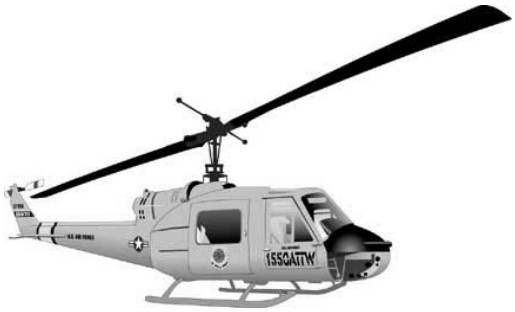

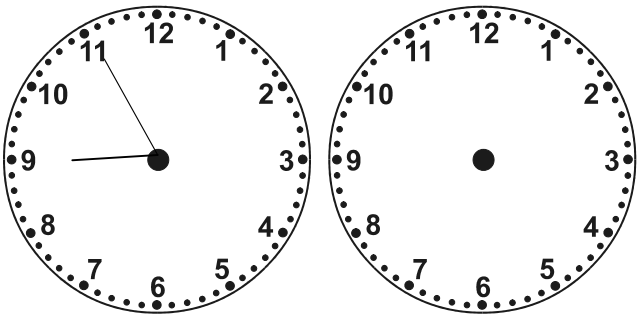

Complete the Activity.

①

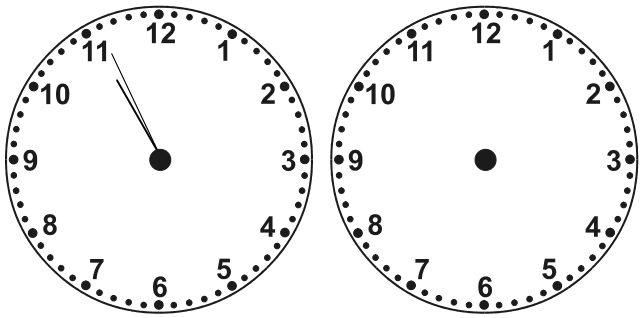

What time will it be in 4 hr 16 min ?

②

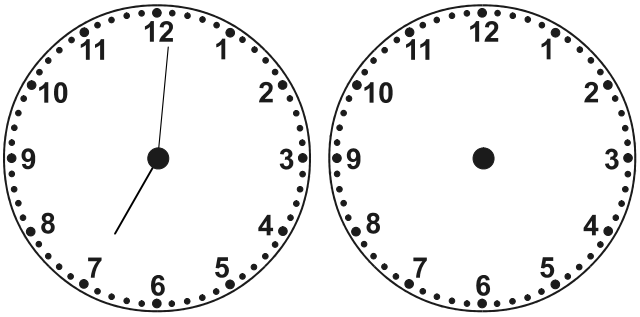

What time will it be in 5 hr 32 min ?

③

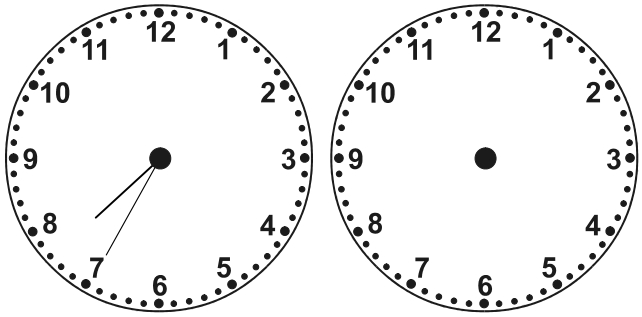

What time will it be in 3 hr 27 min ?

④

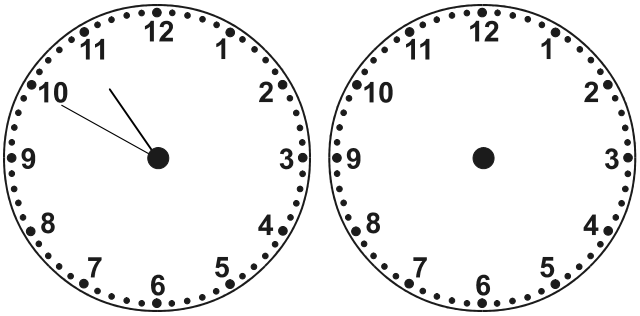

What time will it be in 1 hr 55 min ?

⑤

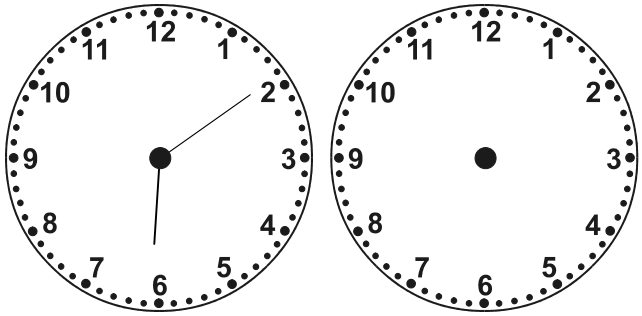

What time will it be in 2 hr 33 min ?

⑥ What time will it be in 3 hr 33 min ?

copyright cybersleuth-kids.com

Score: