Name: Date:

Class: Teacher:

Time Challenge

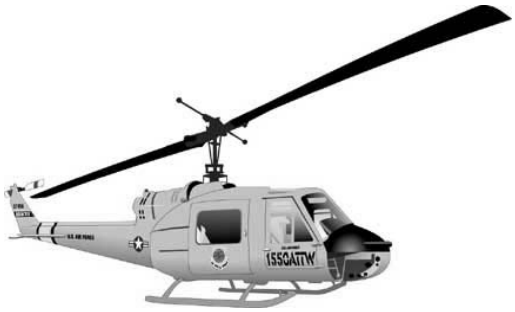

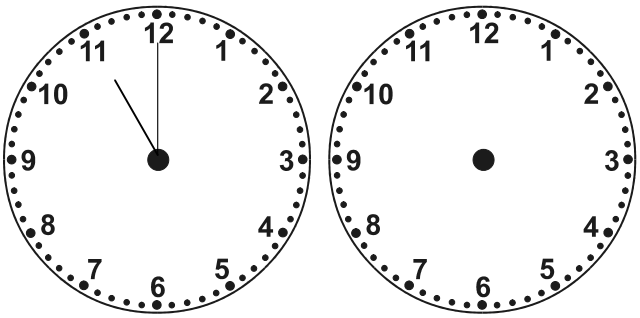

Complete the Activity.

①

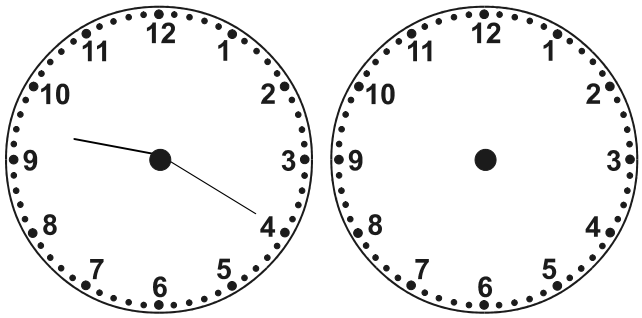

What time was it 4 hr 10 min ago?

②

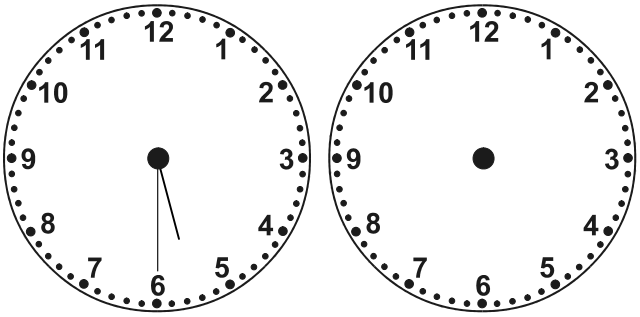

What time was it 1 hr 15 min ago?

③

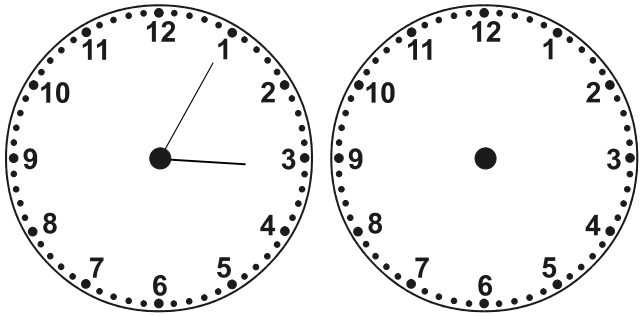

What time was it 3 hr 50 min ago?

④

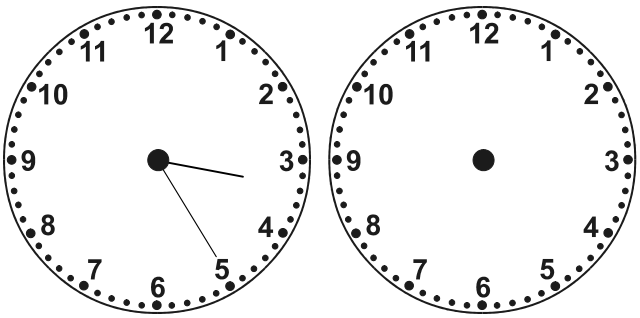

What time was it 5 hr 50 min ago?

⑤

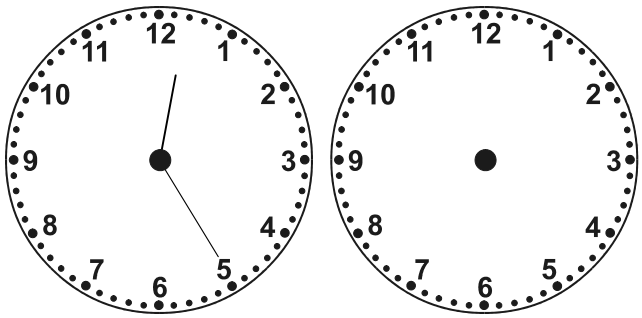

What time was it 2 hr 55 min ago?

⑥ What time was it 5 hr 50 min ago?

copyright cybersleuth-kids.com

Score: