Name: Date:

Class: Teacher:

Time Challenge

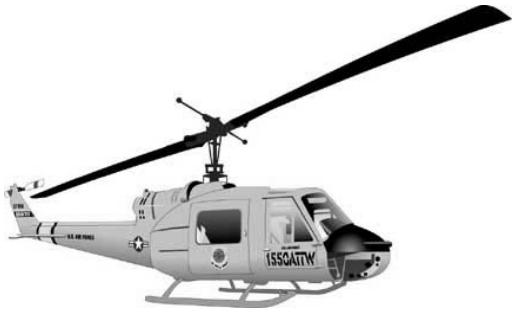

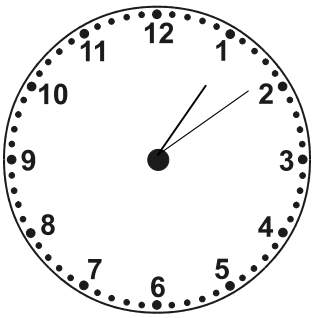

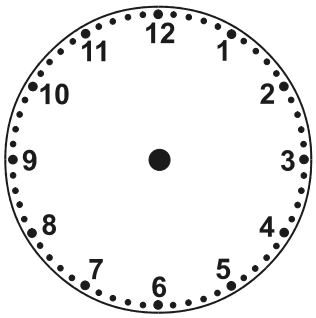

Complete the Activity.

①

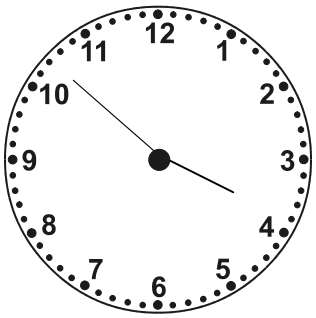

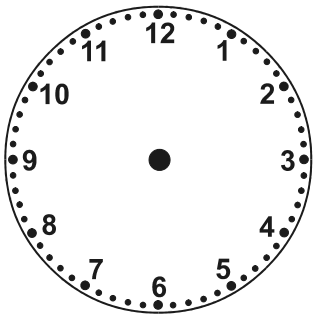

What time will it be in 3 hr ?

②

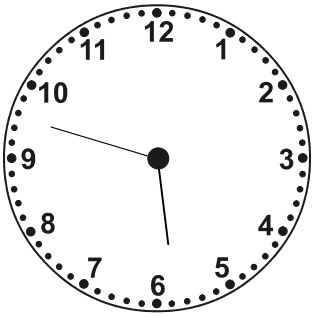

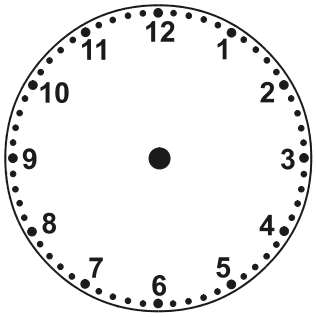

What time will it be in 1 hr 22 min ?

③

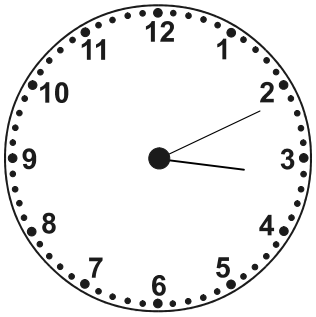

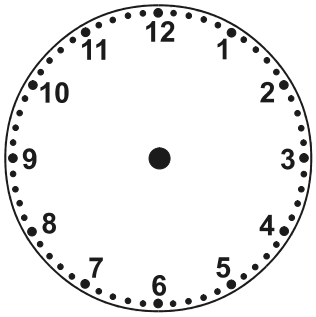

What time will it be in 4 hr 25 min ?

④

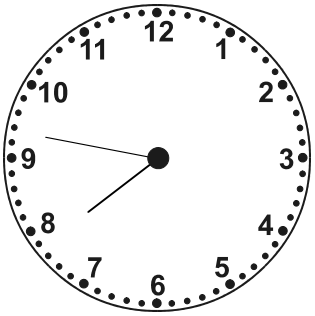

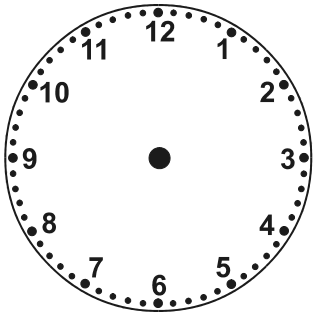

What time will it be in 2 hr 34 min ?

⑤

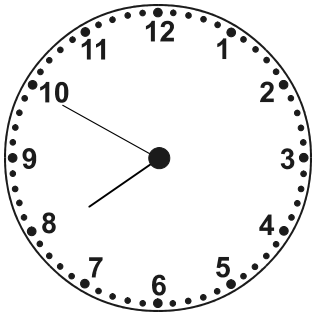

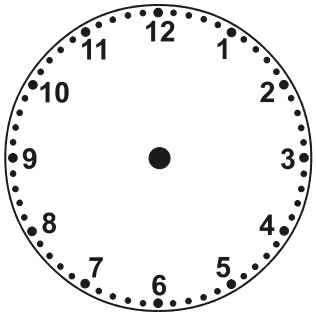

What time will it be in 5 hr 11 min ?

⑥ What time will it be in 2 hr 18 min ?

copyright cybersleuth-kids.com

Score: