Name: Date:

Time Challenge

What time is it?

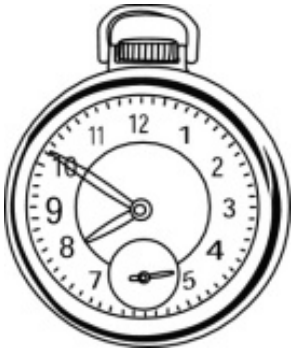

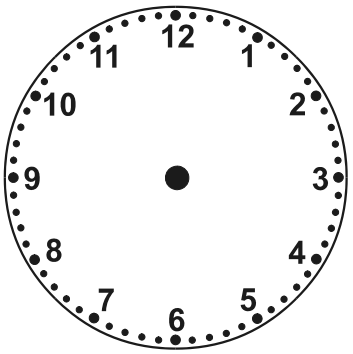

1 6:15

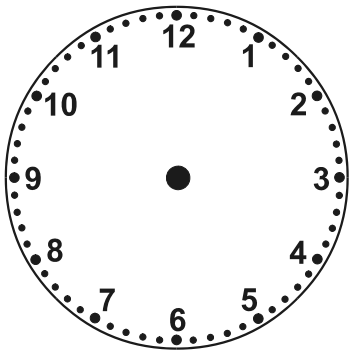

2 9:15

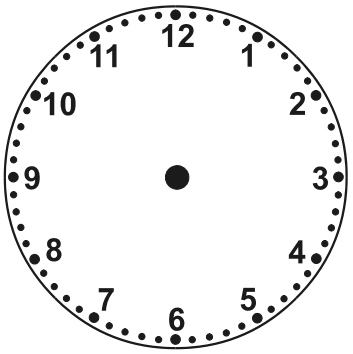

3 4:30

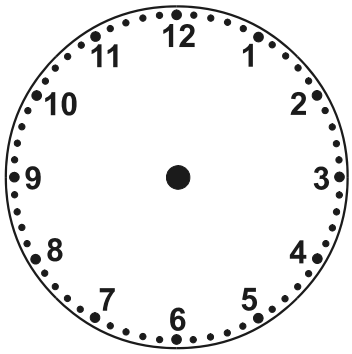

4 12:45

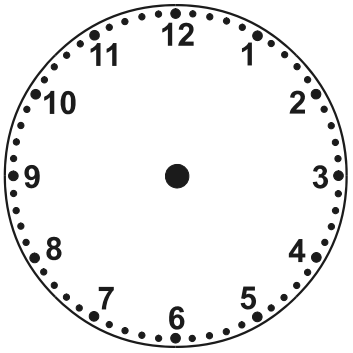

5 6:00

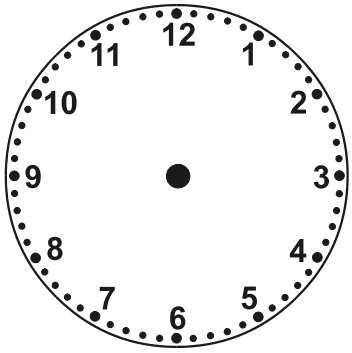

6 3:00

cybersleuth-kids.com 2008

Score: